



Let's count




Three green fish plus two green fish equals a square box.




Two yellow fish plus three yellow fish equals a square box.




Two orange fish equals a square box.



Two green turtles plus two green turtles equals a square box.



Two blue sharks plus one blue shark equals a square box.



Two blue dolphins equals a square box.